**Santa Maria Integrated Learning Environment**

4 Green Avenue Lane, Vasant Kunj, New Delhi-70

**Name:** Saksham **Class:** Prep C **Date:** 9.12.2021

**This worksheet is to be done on 9.12.21**

- Look at the pictures in the first column and collect them from your house.
- Now measure one side of the object using your hand span
- Once you have measured its side and you know how many hand spans it took to measure it, draw those many hand spans in the space given with each object.
- The first one is done for you.

| | | |
|---|---|---|
| 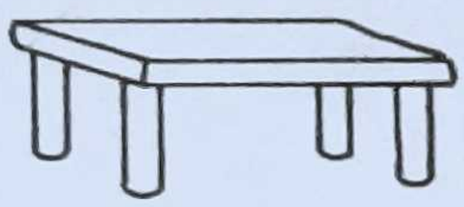 3 | 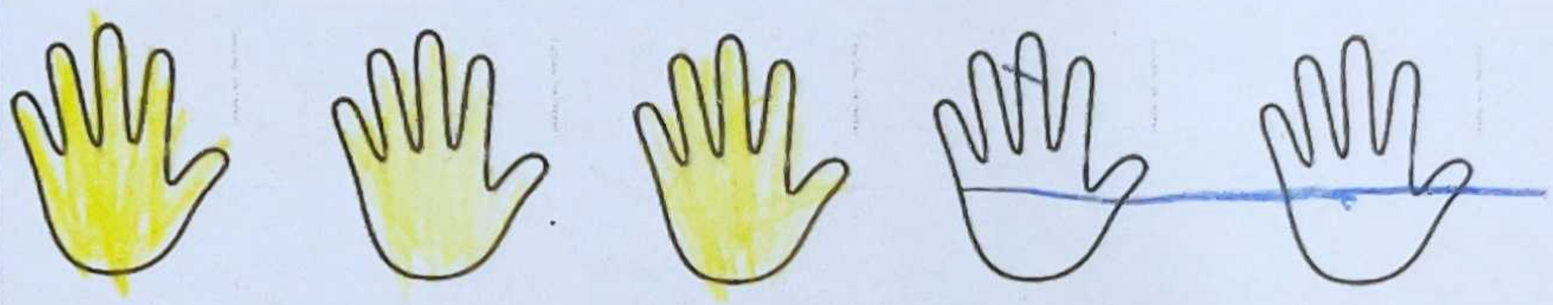 | Papa<br>2 hand spans |
| 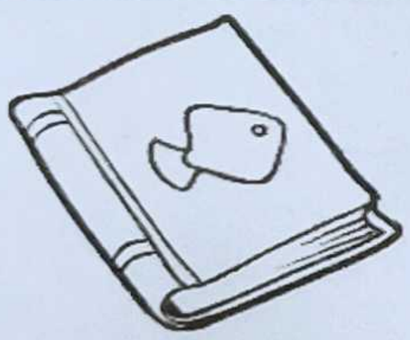 2 | 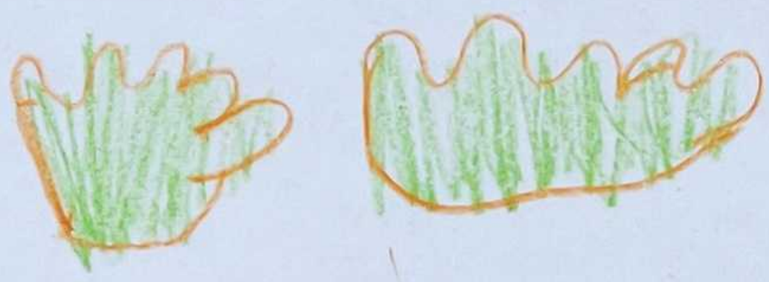 | Papa<br>1 hand span |
| 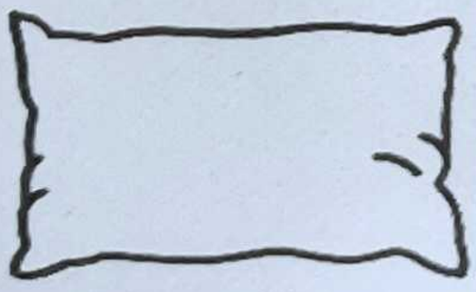 | 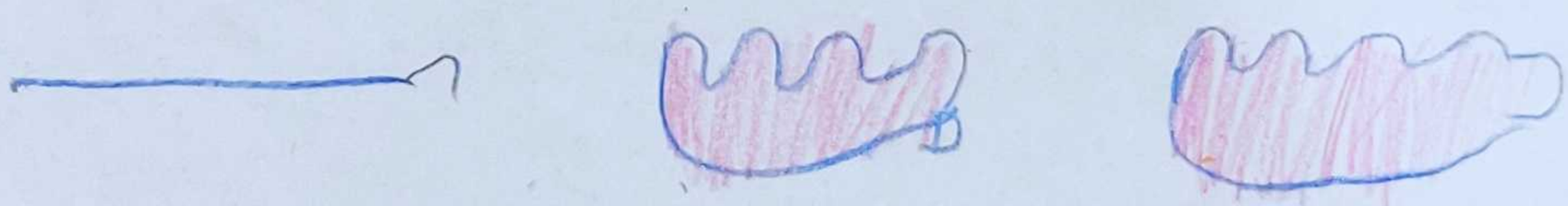 | papa<br>1 hand span |
| 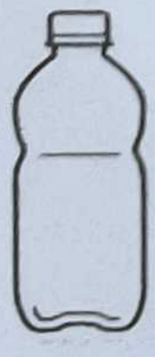 | 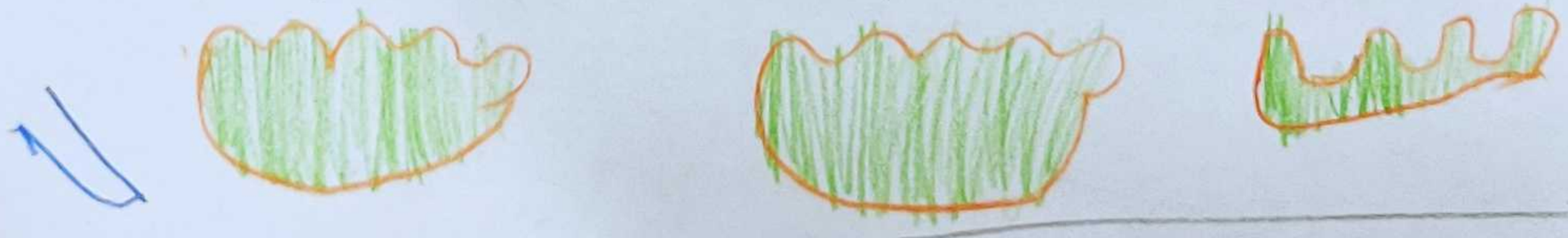 | papa<br>2 hand spans |
| 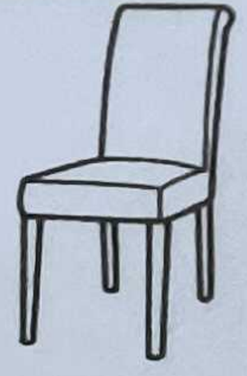 | 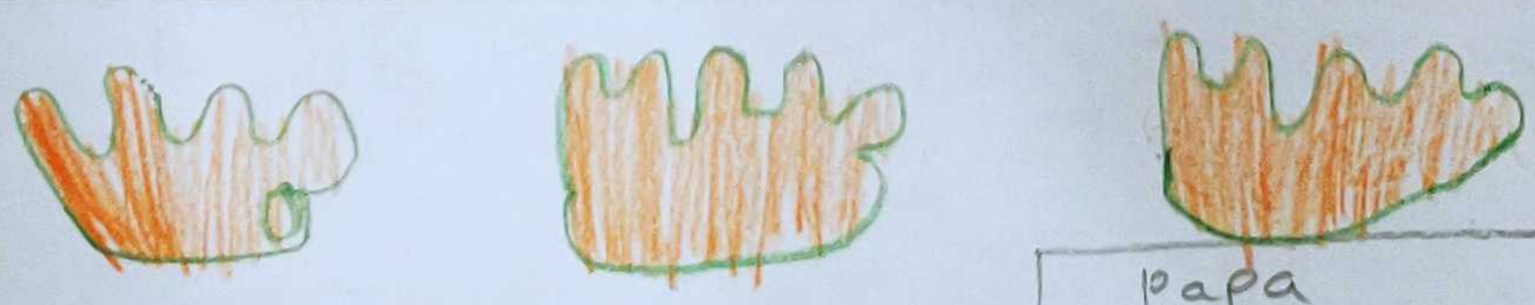 | papa<br>2 hand spans |

hand span is different for papa because the hands are bigger, my (saksham's) hands are smaller.